NAME _____ DATE _____

FINDING NUMBERS BY CONVERSION

Conversion of ones into tens and tens into hundreds by using place value charts.

1) i) Tell the value of the following numbers.

a)

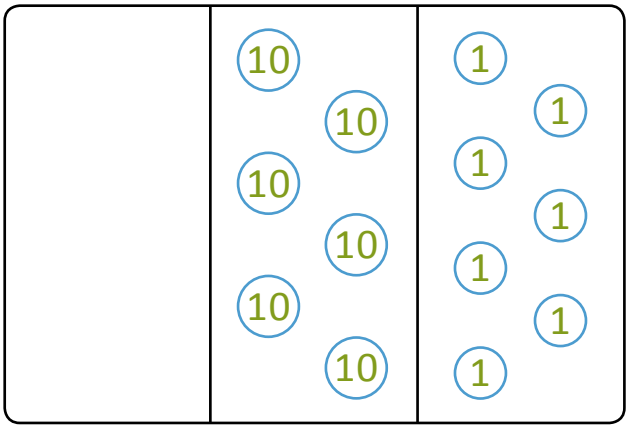

b)

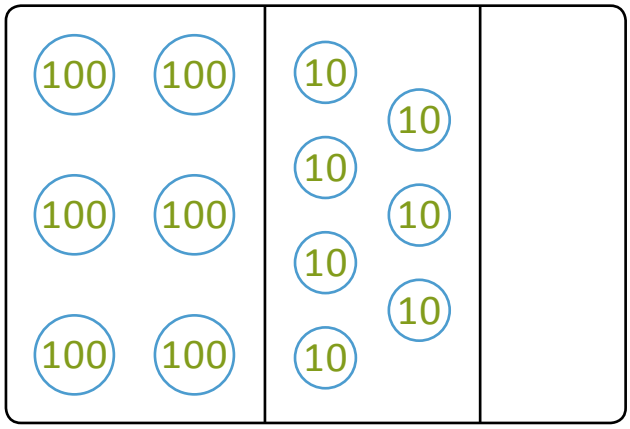

a) ____ b) _____

ii) Fill in the sentences below to tell about the change from 67 to 670.

I changed _____ to _____.

I changed _____ to _____.

2) i) Tell the value of the following numbers.

a)

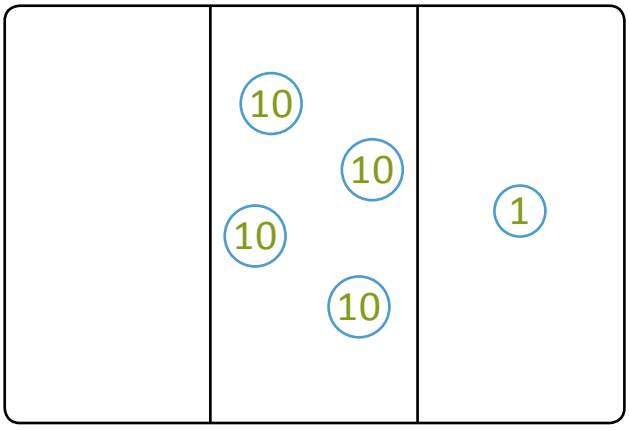

b)

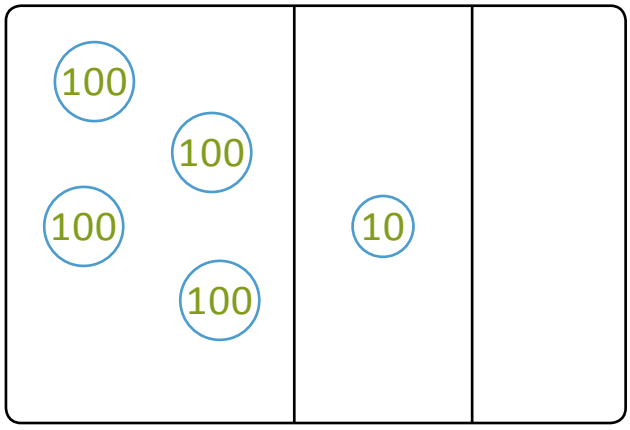

a) ____ b) _____

ii) Fill in the sentences below to tell about the change from 41 to 410.

I changed _____ to _____.

I changed _____ to _____.

edubuzzkids.com © 2013. All Rights Reserved.